NAME _____ DATE _____

READING CLOCKS

Write the time shown on the clock or draw the missing hand on the clock.

1) 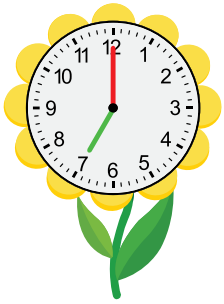

_____

2) 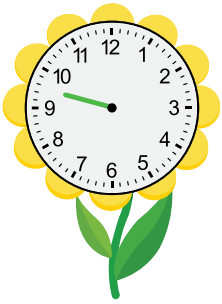

Half past 9 O' clock

3) 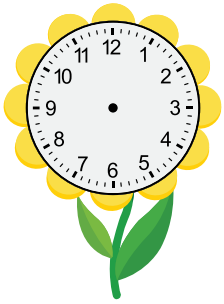

6 O' clock

4) 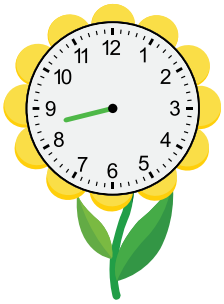

Half past 8 O' clock

5) 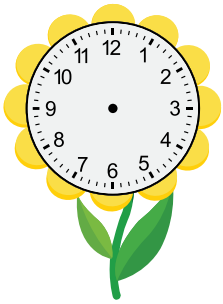

11 O' clock

6) 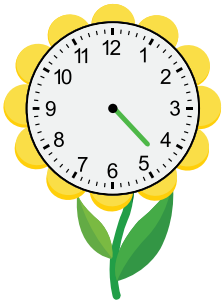

Half past 4 O' clock

7) 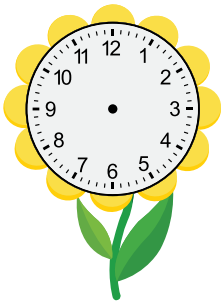

12 O' clock

8) 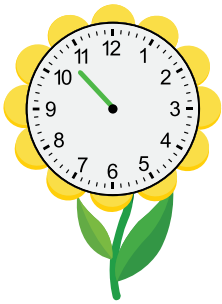

Half past 10 O' clock

9) 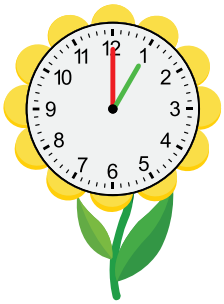

_____

10) 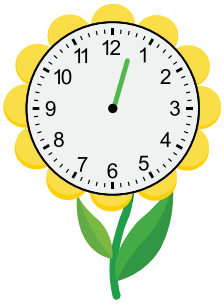

Half past 12 O' clock

11) 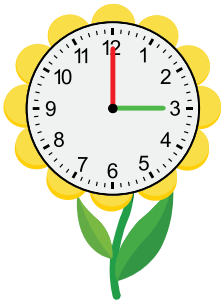

_____

12) 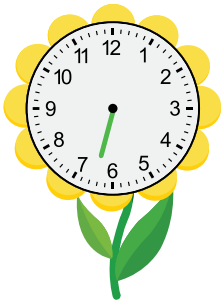

Half past 6 O' clock

edubuzzkids.com © 2013. All Rights Reserved.